Tell the Time: Writing the Time

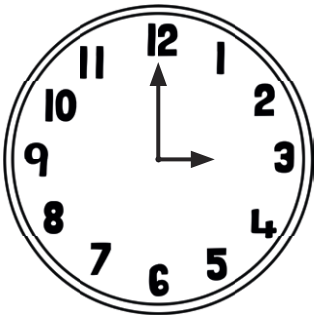

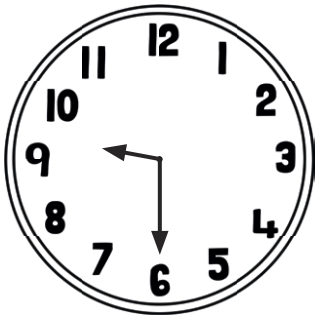

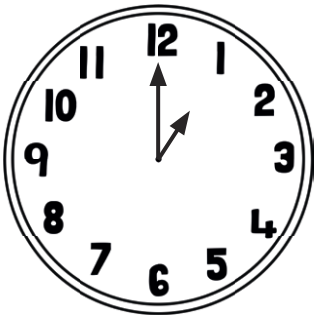

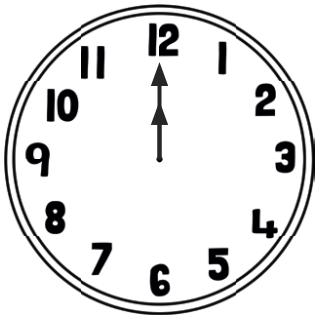

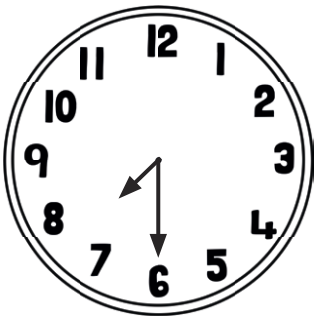

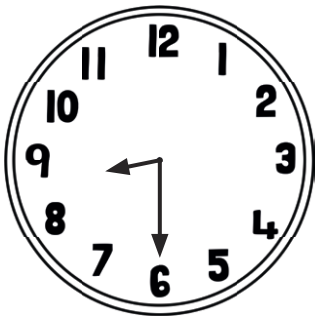

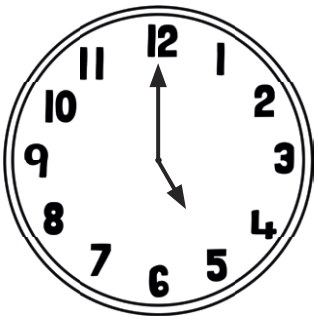

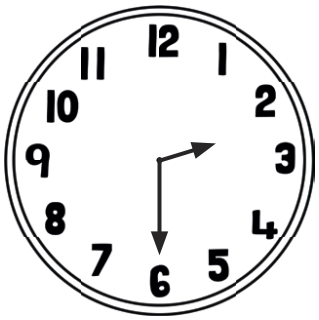

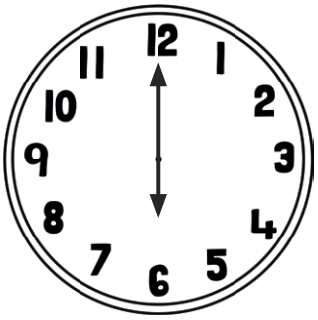

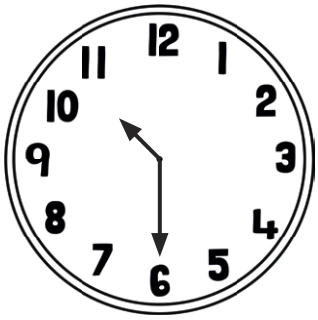

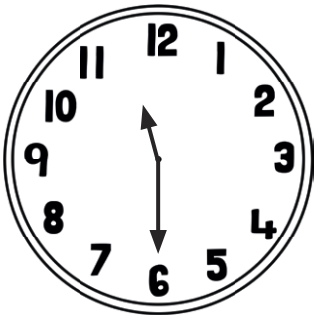

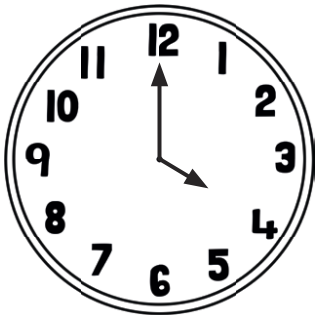

Write the time shown on each clock.

visit twinkl.com

Tell the Time: Drawing the Time

Draw the time on each clock.

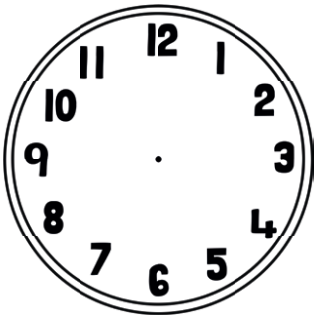

9 o'clock

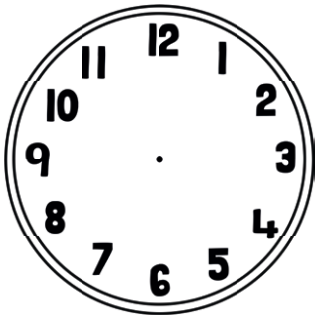

half past 3

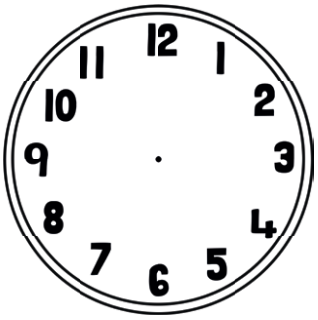

5 o'clock

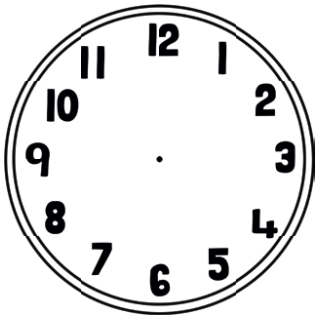

1 o'clock

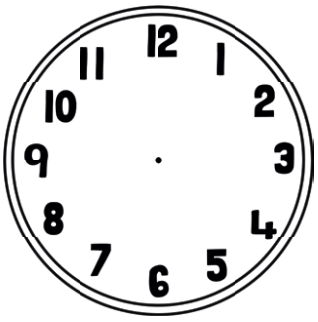

half past 7

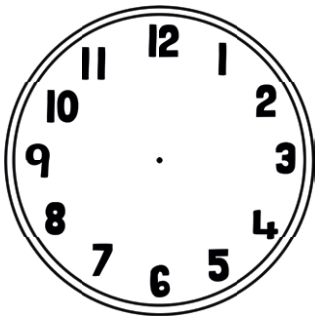

half past 8

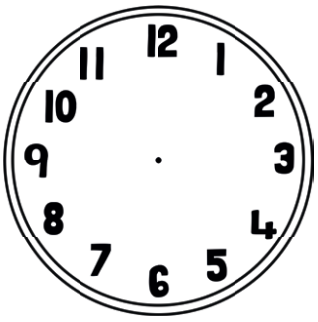

10 o'clock

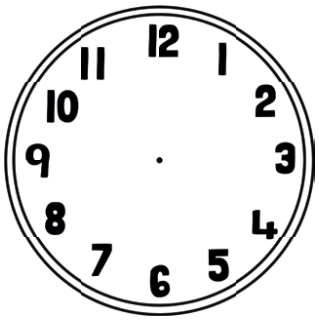

half past 12

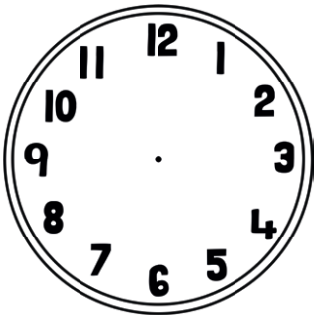

11 o'clock

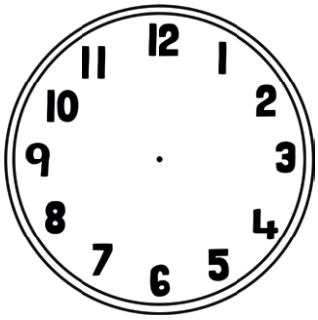

half past 4

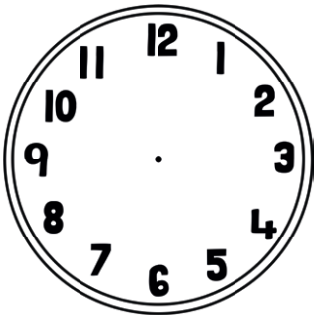

half past 6

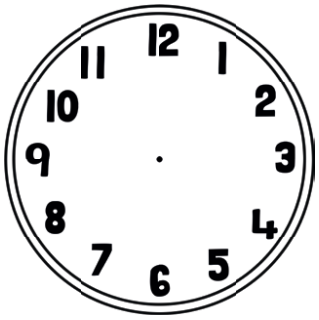

2 o'clock

visit twinkl.com

Tell the Time: Writing the Time
Answers

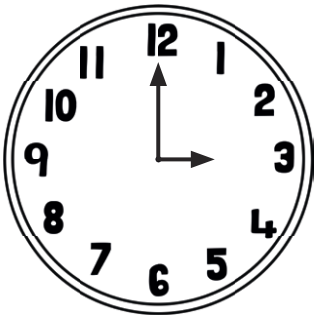

3 o'clock

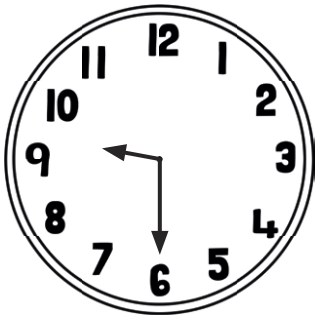

half past 9

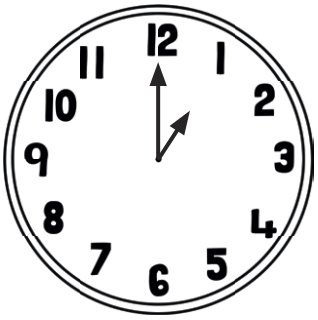

1 o'clock

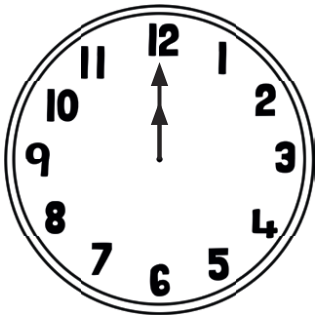

12 o'clock

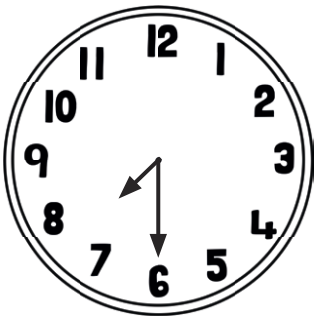

half past 7

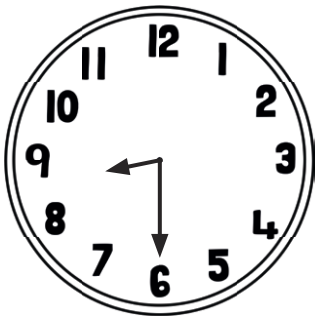

half past 8

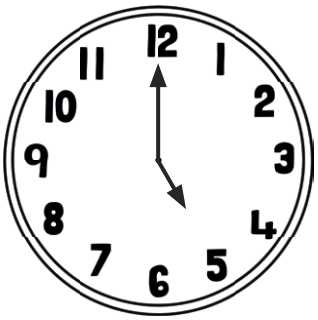

5 o'clock

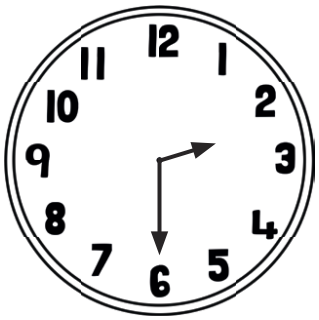

half past 2

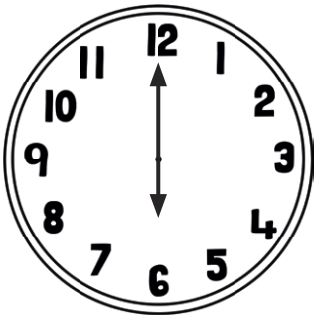

6 o'clock

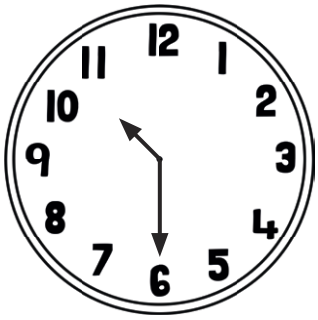

half past 10

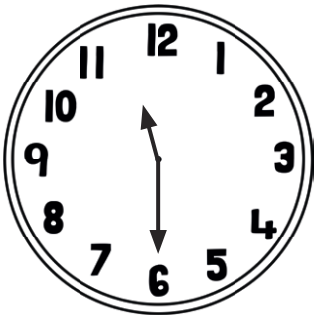

half past 11

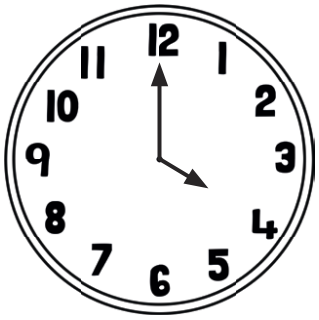

4 o'clock

Tell the Time: Drawing the Time **Answers**

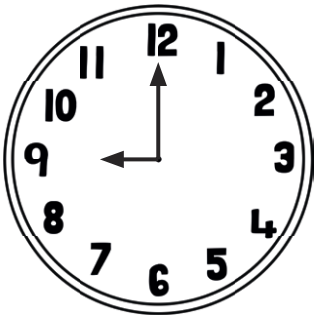

9 o'clock

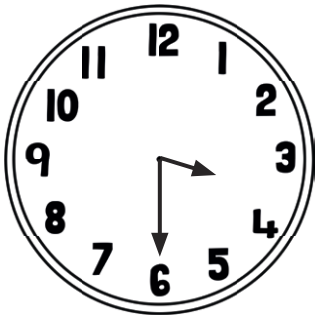

half past 3

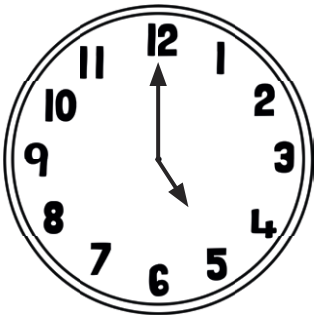

5 o'clock

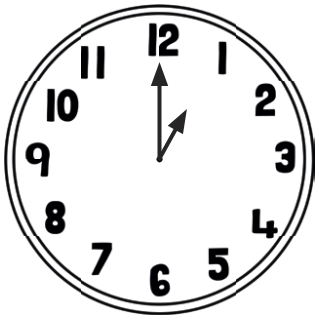

1 o'clock

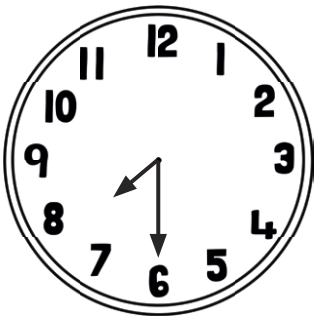

half past 7

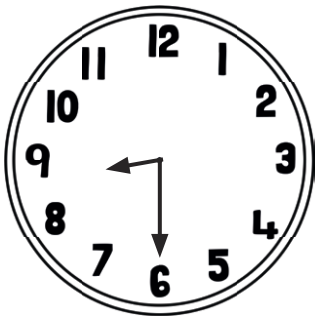

half past 8

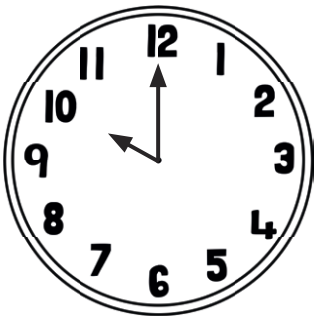

10 o'clock

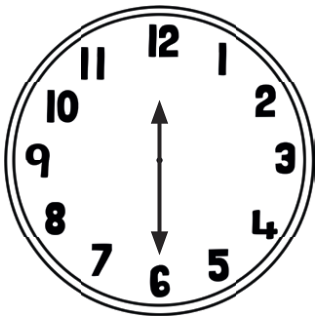

half past 12

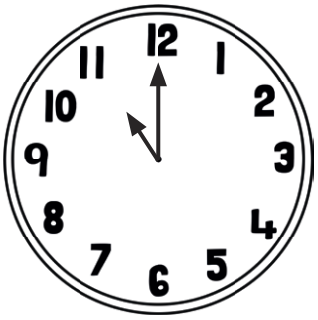

11 o'clock

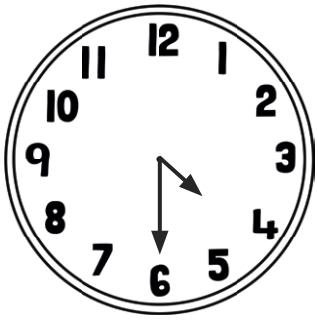

half past 4

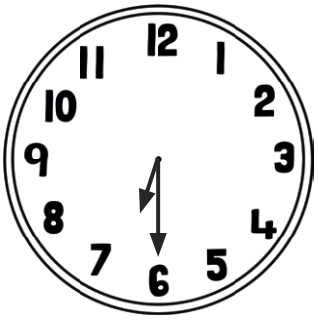

half past 6

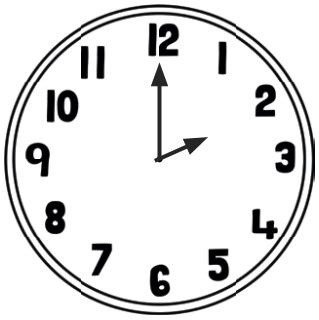

2 o'clock