# Year 3, Week 1, 23.3.20

Maths No Problem workbook, Chapter 9,  Lesson 1-5, Pages Pages 35 - 40

# Telling the Time

Lesson 1

## In Focus

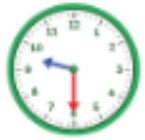

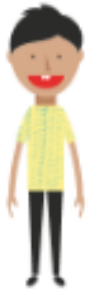

Sam asked Ravi where he was at 9:30 and
Ravi said he was in school.
Later, he said he was at home at 9:30.

Could Ravi have been telling the truth?

## Let's Learn

1

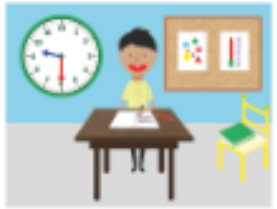

Ravi was in class at half past nine in the morning.
We write the time as **9:30 a.m.**

We use **a.m.** to tell the time from just after
12 midnight to just before 12 noon.

2

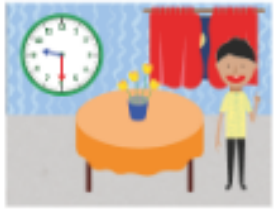

Ravi was at home at half past nine at night.
We write the time as **9:30 p.m.**

We use **p.m.** to tell the time from just after
12 noon to just before 12 midnight.



3

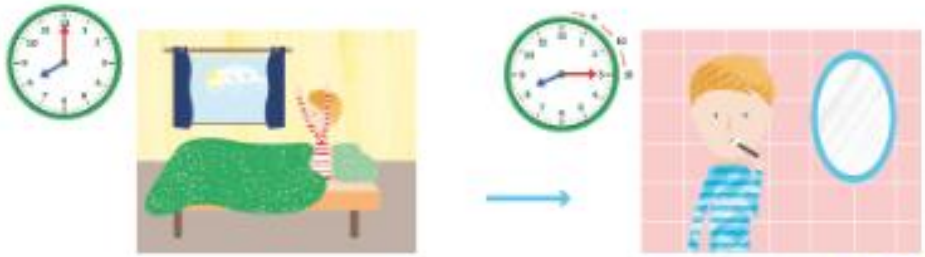

Sam brushes his teeth at 8:15 in the morning.
We write the time as **8:15 a.m.**

The hour hand is just after 8.

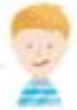

4

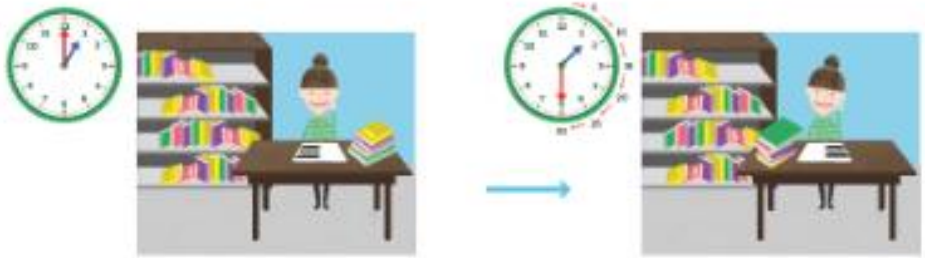

Emma finishes reading her book at 1:30 in the afternoon.
We write the time as 1:30 _____.

Where is the hour hand?

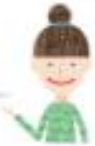

5

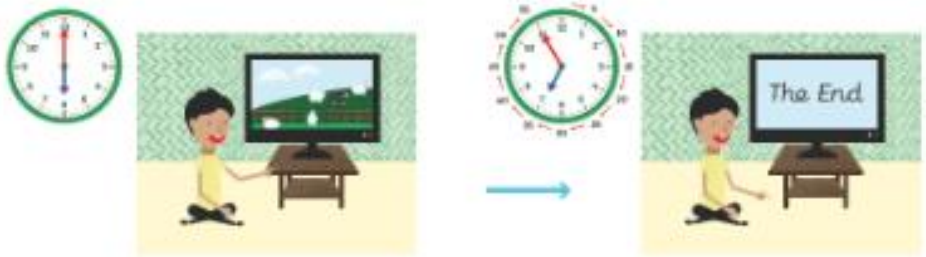


The programme ends at 6:55 in the evening.
We write the time as 6:55 _____.

The hour hand is almost at 7.

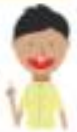

## Activity Time

**Play in pairs.**

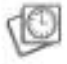

What you need:

1. Choose a card.
2. Tell the time with your partner.
3. Tell your partner what you usually do at a.m.
4. Tell your partner what you usually do at p.m.
5. Switch roles, choose a new card and repeat 2 to 4.

## Guided Practice

Tell the time using **a.m.** or **p.m.**

(a)

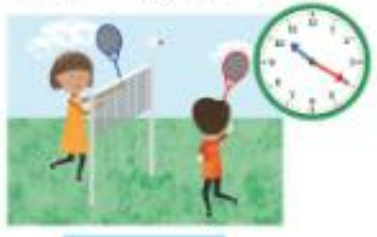

(b)

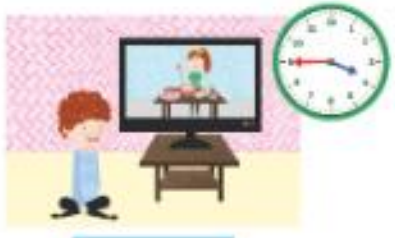

(c)

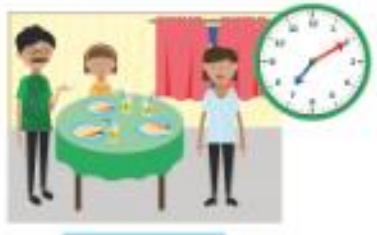

(d)

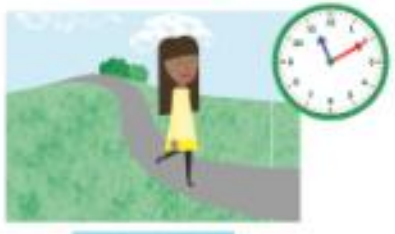

Complete Worksheet **1** – Page **35**

# Telling the Time

Lesson 2

## In Focus

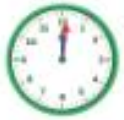

What time does the clock show?

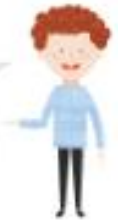

Using a 🕐, turn the minute hand to show one hour. What do you notice about the hour hand?

## Let's Learn

1

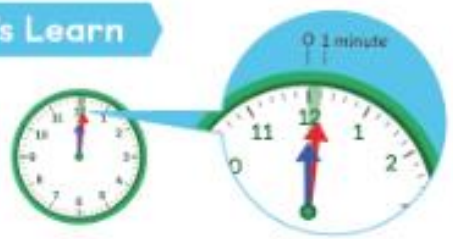


Each small marking on the clock face stands for 1 minute.
The minute hand shows 1 minute after the hour, so the time is 12:01.

2

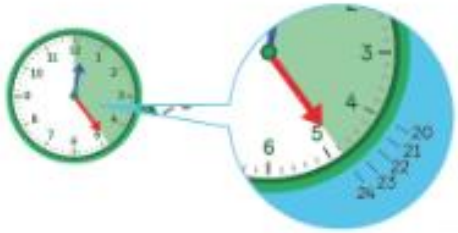


We can count on in fives.

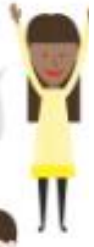

The time is _____.

The train is arriving at 12:24 in the afternoon. Should we use a.m. or p.m.?

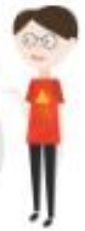



3

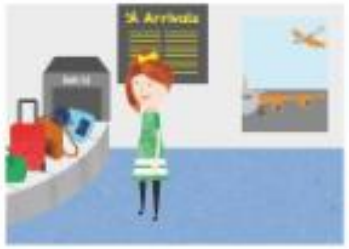


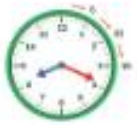

The flight arrived at _____ a.m.

4

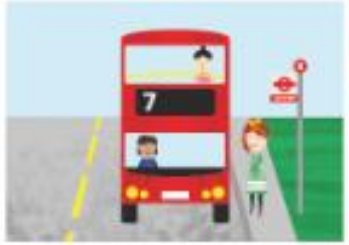


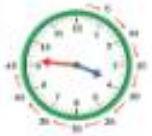

The bus arrived at _____ p.m.

## Activity Time

**Work in groups of 4.**

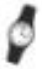

What you need:

1. Everyone wears a 'watch' with different times ⌚.
2. Ask someone in the group the time his/her watch shows.
3. Instead of telling you the time, that person shows you his or her watch.
4. Record their name and the time the watch shows.
5. Repeat 2 to 4 with another person in the group.

| name | time |
|---|---|
| | |
| | |

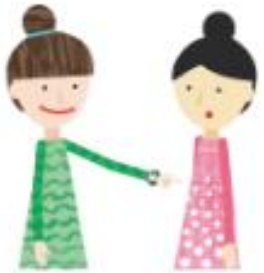

## Guided Practice

Write the time.

(a)

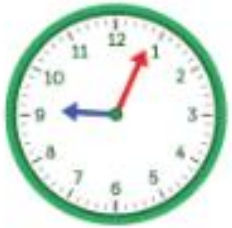

(b)

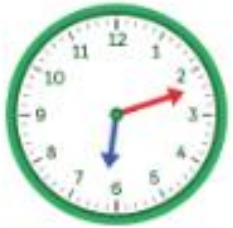

(c)

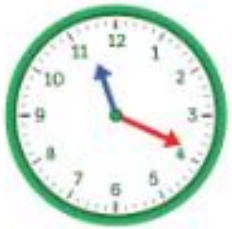

(d)

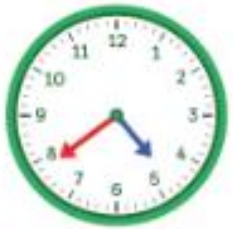

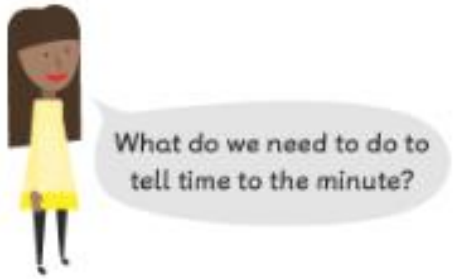


Complete Worksheet **2** – Page **36**

# Telling the Time

Lesson 3

## In Focus

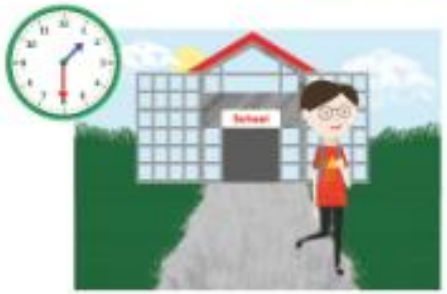

Charles leaves school at 1:30 p.m.
Can you tell the time in other ways?

## Let's Learn

1. 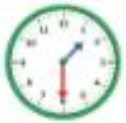

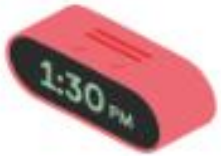

It is 1:30 p.m.
It is 1:30 in the afternoon.

2. 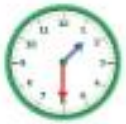
It is half past one in the afternoon.

3. 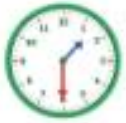
It is 30 minutes past one in the afternoon.

4. Charles arrives in school at 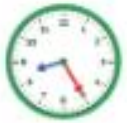 every school day.

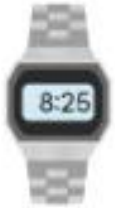


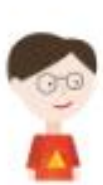


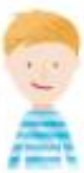


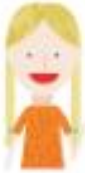




## Guided Practice

1. Tell the time in as many ways as you can.

(a) 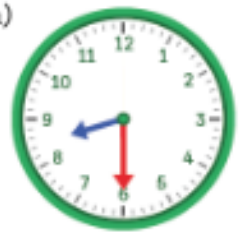
morning

(b) 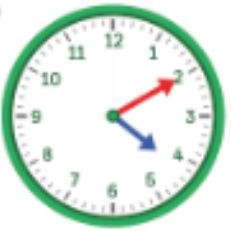
afternoon

(c) 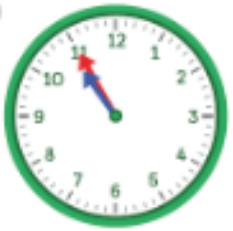
night

2. 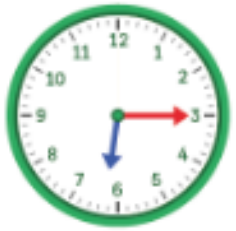

It is ____ minutes past ____ in the morning.

Tell the time in another way.

3. 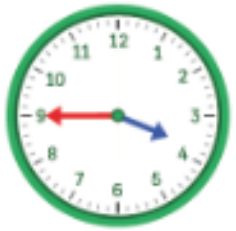

It is ____ to ____ in the afternoon.

Write down the time using a.m. or p.m.

____

Complete Worksheet 3 – Page 37

# Telling the Time

Lesson 4

## In Focus

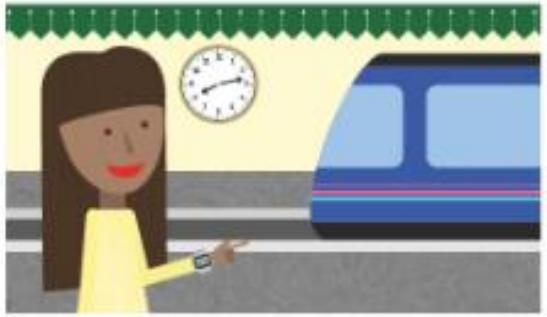

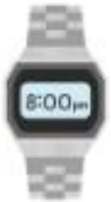


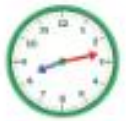

At what time did the train arrive?

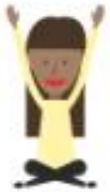

The watch is not showing the correct time.

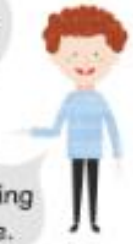

The clock is showing the correct time.

## Let's Learn

1

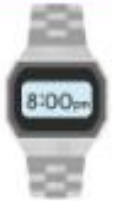


It shows 8 o'clock at night.
We write it as 8:00 p.m.

2

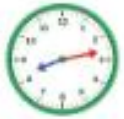

It shows 13 minutes past 8 at night.
We write it as 8:13 p.m.

The train arrived at 8:13 p.m.



## Guided Practice

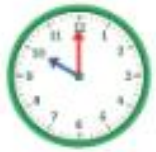

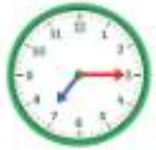

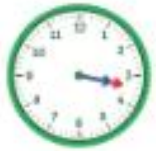

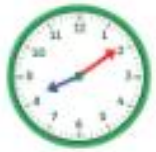

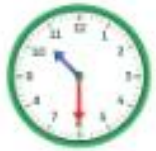

Match the clocks that show the same time.

- 07:15 AM
- 08:09 AM
- 10:30 AM
- 03:17 PM
- 10:00 PM

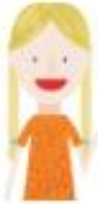

The time is ☐ minutes past ☐.

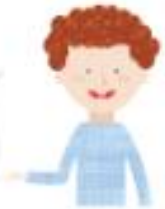

Can you suggest something that might happen at each of these times?

Complete Worksheet 4 – Page 38

# Telling the Time

Lesson 5

## In Focus

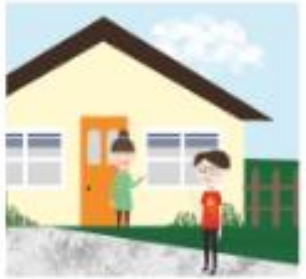

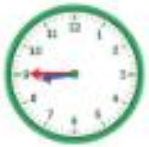

It is 8:45 a.m.

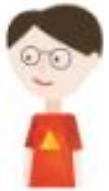

Charles

No, it is 9:45 a.m.

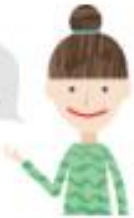

Emma

Who is correct? Why?

## Let's Learn

**1**

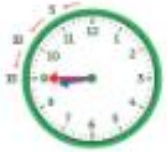

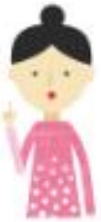

It is past 8 o'clock.
It is before 9 o'clock.

It is 15 minutes before 9 o'clock.

It is 15 minutes to 9 in the morning.
It is 8:45 a.m.

**2** What time does each clock show?

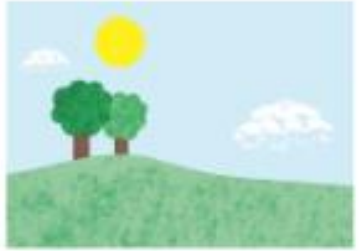

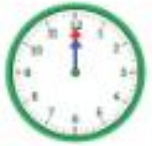

It is noon.



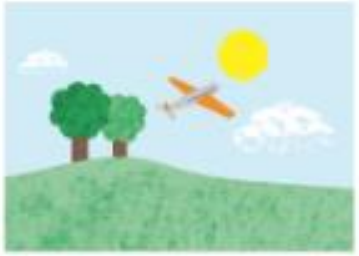

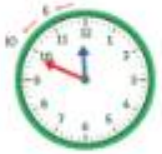

It leaves at 11 minutes to noon.

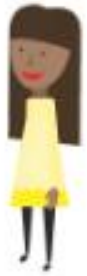

The plane leaves at 11:49 a.m.
The plane leaves at 11 minutes to 12 in the morning.

**3**

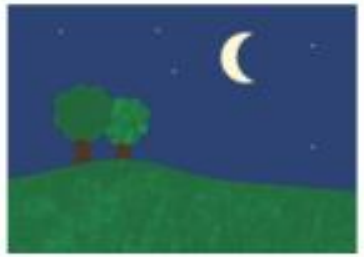

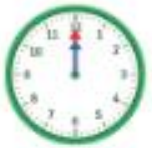

What time does each clock show?

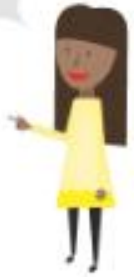

It is midnight.

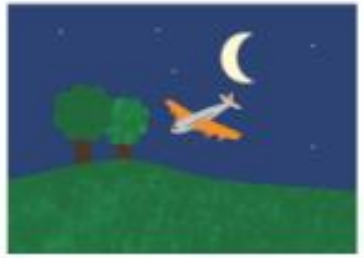

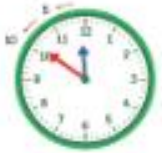

It arrives at 9 minutes to midnight.

The flight arrives at 11:51 p.m.
The flight arrives at 9 minutes to 12 at night.

## Guided Practice

**1**

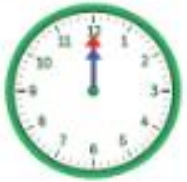

Tell the time.

It could be _____ or _____.

**2** Tell the time. Write in a.m. or p.m.

(a)

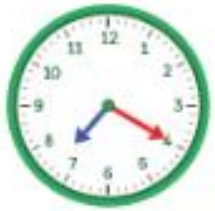

20 minutes past ☐

in the morning

☐

(b)

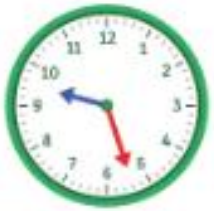

☐ minutes past 9

at night

☐

(c)

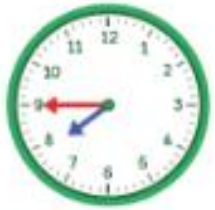

15 minutes to ☐

in the morning

☐

(d)

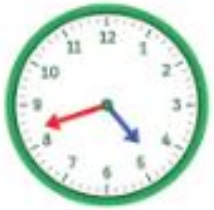

☐ minutes to 5

in the afternoon

☐

**3** Where should the missing minute hand be pointing?

(a)

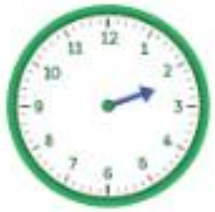

23 minutes past 2

(b)

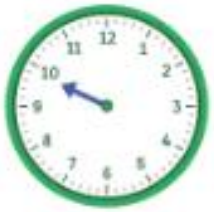

8 minutes to 10

Complete Worksheet **5** – Page **39 - 40**